Q.1 One atomic mass unit is defined as a mass exactly equal to one twelfth the mass of one atom.

Options :

a. Hydrogen

b. Carbon-12

c. Oxygen

d. Sulphur

- Chosen Option : b
- Correct Answer: b

Q.2 In the modern periodic table, the period indicates the value of

Options :

a. atomic number

b. atomic mass

c. principal quantum number

d. Azimuthal quantum number

- Chosen Option : a
- Correct Answer: c

Q.3 One mole of H_2O + one mole of CO are taken in a10 L vessel and heated to 725 K. At equilibrium 40% of water (by mass) reacts with CO according to the equation H_2O (g) + CO (g) $\leftrightharpoons$ H_2 (g) + CO_2 (g) The equilibrium constant is equal to

Options :

a. 0.88

b. 0.66

c. 0.44

Careers360

d. 0.22

- Chosen Option : c
- Correct Answer: c

Q.4 What is the number of s-electron in the valence shell of alkaline earth metals.

Options :

a. Zero

b. One

c. Two

d. Three

- Chosen Option : b
- Correct Answer: c

Q.5 In the Lassaigne's test for nitrogen in an organic compound, the Prussian blue color is obtained due to the formation of

Options :

a. $Na_4 [Fe(CN)_6]_3$

b. $Fe_4 [Fe(CN)_6]_3$

c. $Fe_2 [Fe(CN)_6]_3$

d. $Fe_3 [Fe(CN)_6]_3$

- Chosen Option : b
- Correct Answer: b

Q.6 If $\log_x\left(\frac{16}{9}\right) = -\frac{1}{2}$, then the value of x is equal to

Careers360

Options :

a. $\frac{3}{4}$

b. $\frac{4}{3}$

c. $\frac{81}{256}$

d. $\frac{256}{81}$

- Chosen Option : c
- Correct Answer: c

Q.7 The number of integral values of k for which the equation $7\cos x + 5\sin x = 2k + 1$ has a solution is

Options :

a. 4

b. 8

c. 10

d. 12

- Chosen Option : d
- Correct Answer: b

Q.8 The orthocenter of the triangle formed by the lines $x = 0, y = 0$ & $x + y = 1$ is

Options :

a. $\left(\frac{1}{3}, \frac{1}{3}\right)$

b. $\left(\frac{1}{2}, \frac{1}{2}\right)$

c. $(0,0)$

Careers360

d. $(1,1)$

- Chosen Option : b
- Correct Answer: c

Q.9

The value of $\lim_{x \to \pi/2} \frac{\left(1-\tan\left(\frac{x}{2}\right)\right)(1-\sin x)}{\left(1+\tan\left(\frac{x}{2}\right)\right)(\pi-2x)^3}$ is

Options :

a. 0

b. $\frac{1}{32}$

c. ∞

d. $\frac{1}{8}$

- Chosen Option : b
- Correct Answer: b

Q.10 The sum of the series ${}^{20}C_0 - {}^{20}C_1 + {}^{20}C_2 - \cdots + {}^{20}C_{10}$ is

Options :

a. 0

b. ${}^{20}C_{10}$

c. $-\frac{1}{2}\left({}^{20}C_{10}\right)$

d. $\frac{1}{2}\left({}^{20}C_{10}\right)$

- Chosen Option : c
- Correct Answer: d

Careers360

Q.11 Two charged spheres of radii R1 and R2 are having equal charge density. What is the ratio of their potential?

Options :

a. R2/R1

b. $(R2/R1)^2$

c. $(R1/R2)^2$

d. R1/R2

- Chosen Option : c
- Correct Answer: d

Q.12 The magnetic induction at a point P which is at a distance of 4 cm from a long current carrying wire is 10^{-8} tesla. The field of induction at a distance of 12 cm from the same current would be

Options :

a. 3.33×10^{-9} tesla

b. 1.11×10^{-4} tesla

c. 3×10^{-3} tesla

d. 9×10^{-2} tesla

- Chosen Option : b
- Correct Answer: a

Q.13 When light travels from an optically rarer medium to an optically denser medium, the velocity decreases because of change in

Options :

a. Frequency

Careers360

b. Wavelength

c. Amplitude

d. Phase

- Chosen Option : c
- Correct Answer: b

Q.14 The ionization energy of hydrogen atom is 13.6 eV. The ionization energy of helium atom would be

Options :

a. 27.2eV

b. 13.6eV

c. 54.4eV

d. 6.8eV

- Chosen Option : a
- Correct Answer: c

Q.15 In Ge sample, gallium is added as impurity. The resultant sample will behave as

Options :

a. Conductor

b. A P- type semiconductor

c. An N -type semiconductor

d. An insulator

- Chosen Option : b
- Correct Answer: b

Q.16 The Anangpur Building Centre in Faridabad was established by which of the following Indian Architects?

Careers360

Options :

a. Bijoy Jain

b. Laurie Baker

c. B.V. Doshi

d. Anil Laul

- Chosen Option : --
- Correct Answer: d

Q.17 The Bihar Museum at Patna was designed by which of the following architects?

Options :

a. Flying Elephant

b. Maki and Associates

c. Peter Zumthor

d. Hafeez Contractor

- Chosen Option : --
- Correct Answer: b

Q.18 Which diagram would you use to represent A ∩ B′

Options :

a. 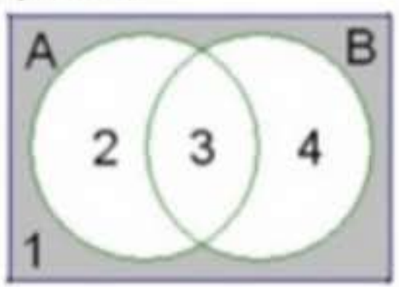

Careers360

b. 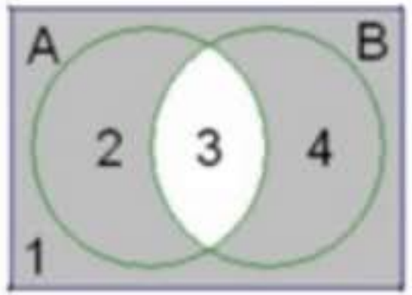

c. 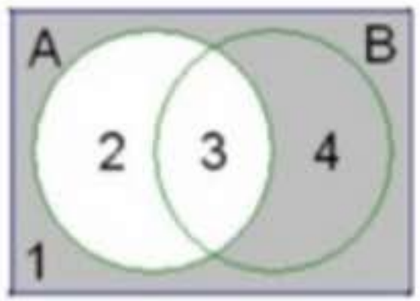

d. 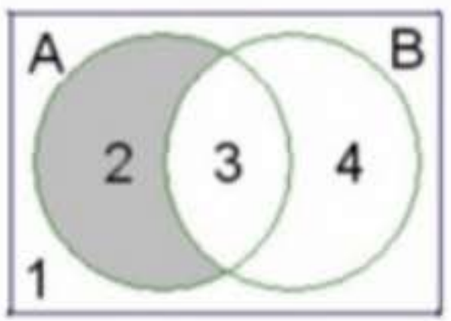

- Chosen Option : --
- Correct Answer: d

Q.19 What is the minimum number of edges a regular octahedron have

Options :

a. 6

b. 8

c. 12

d. 18

Careers360

- Chosen Option : --
- Correct Answer: c

Q.20 Which of the following is contra positive of the statement "You win the game if you know the rules but are not over confident."

Options :

a. If you lose the game then you don't know the rules or you are over confident.

b. If you don't know the rules or are over confident you lose the game

c. If you know the rules and are over confident then you win the game

d. A necessary condition that you know the rules or you are not over confident is that you win the game.

- Chosen Option : c
- Correct Answer: a

Q.21 Vertical element in a building is

Options :

a. Architrave

b. Pediment

c. Cladding

d. Pilaster

- Chosen Option : c
- Correct Answer: d

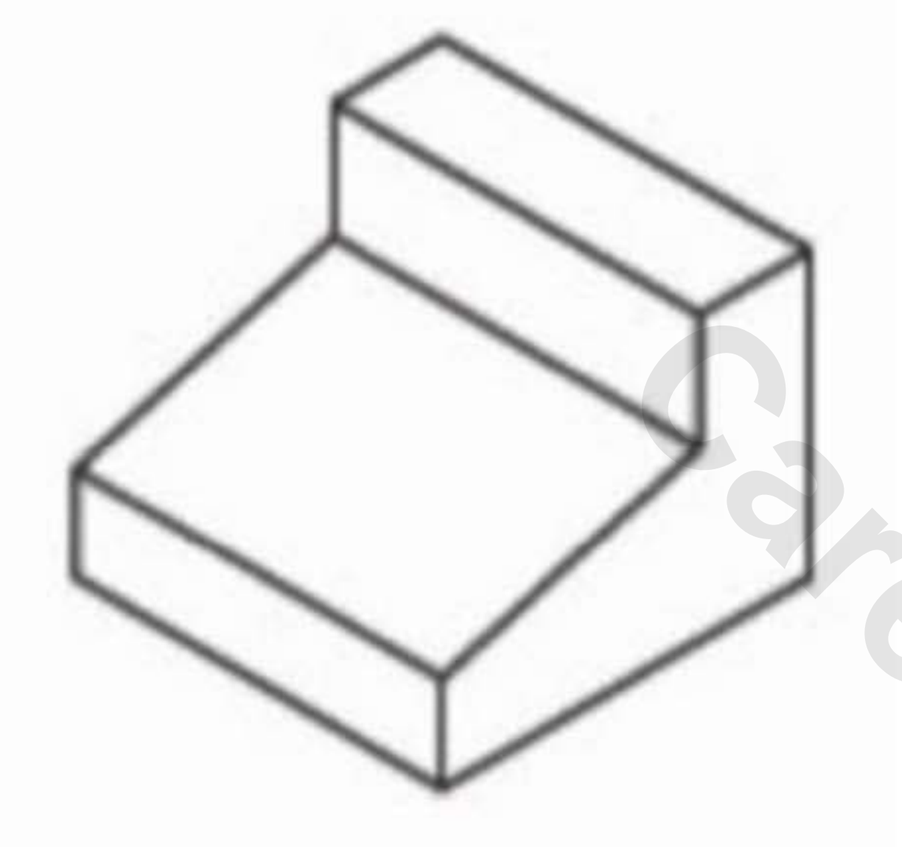

Q.22 How many edges are there in the object shown below?

Careers360

Options :

a. 14

b. 20

c. 18

d. 16

- Chosen Option : b
- Correct Answer: c

Q.23

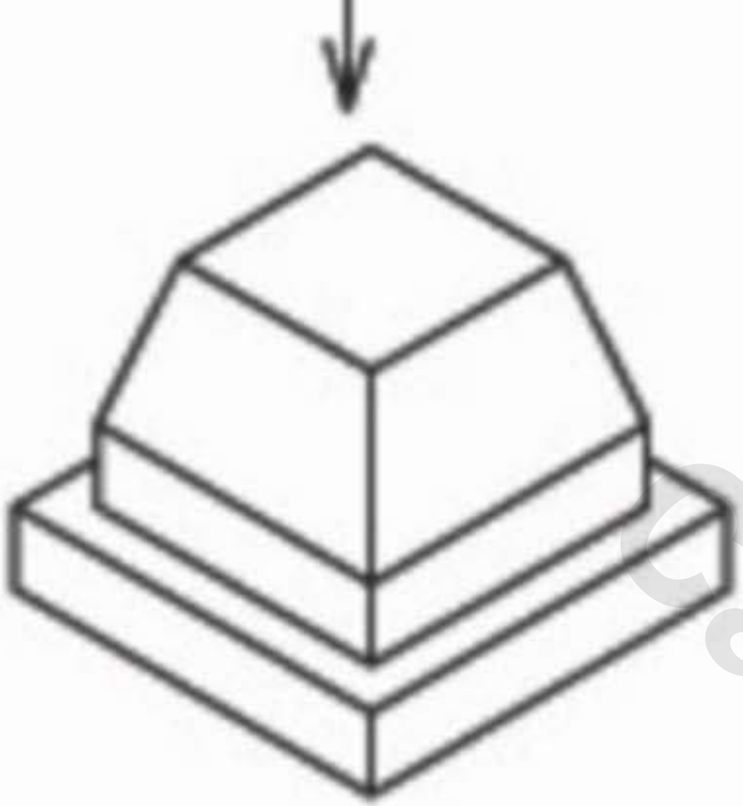

How does the object appear when seen from the direction of the arrow

Careers360

Options :

a.

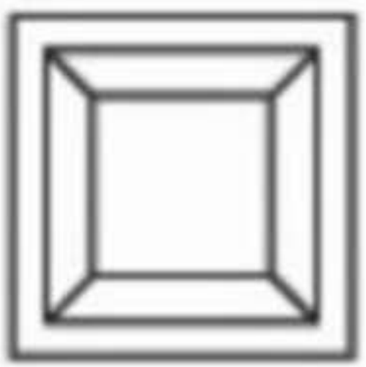

b.

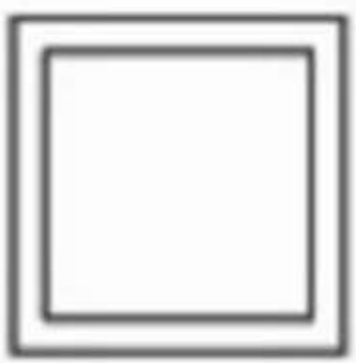

Careers360

c. 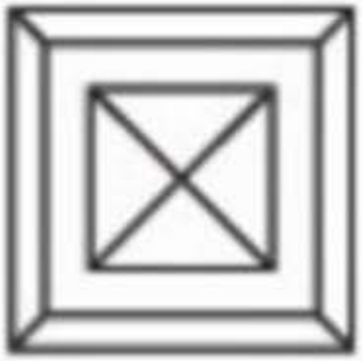

d. 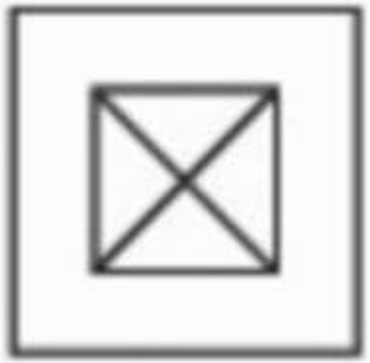

- Chosen Option : --
- Correct Answer: a

Q.24 Which architectural firm has been awarded the design of N Delhi's Central Vista?

Options :

a. Stup Consultants

b. Foster and Partners

c. HCP Designs

d. Bjarke Ingels Group

- Chosen Option : b
- Correct Answer: c

Q.25 Which Venn Diagram represents A U (C ' U B)

Options :

Careers360

a.

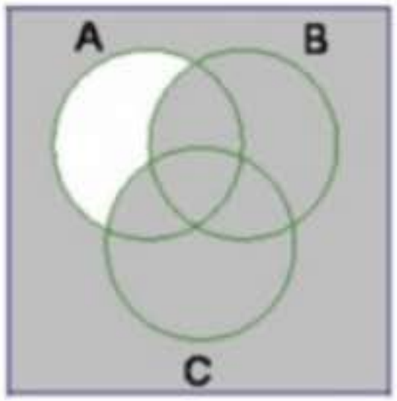

b.

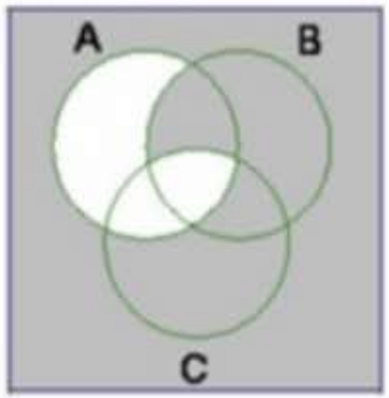

c.

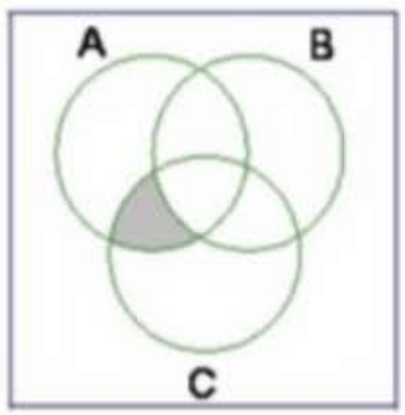

d.

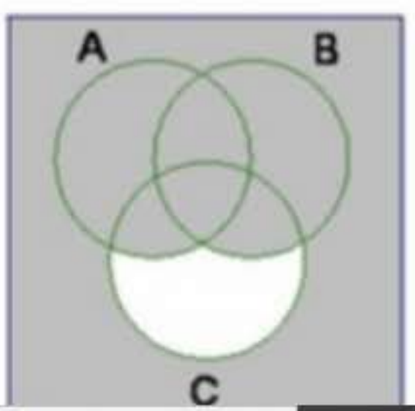

Careers360

- Chosen Option : --
- Correct Answer: d

Q.26 Who was awarded the Pritzker award for architecture in 2019

Options :

a. Shelley McNamara

b. Shigeru Ban

c. B. V. Doshi

d. Arata Isozaki

- Chosen Option : --
- Correct Answer: d

Q.27 INTACH focuses on

Options :

a. Construction management

b. Heritage

c. Urban Planning

d. Rural Housing

- Chosen Option : --
- Correct Answer: b

Q.28 IGBC stands for

Options :

a. International Green Building Council.

b. Institute of Green Building and Conservation

c. Indian Green Building Council

Careers360

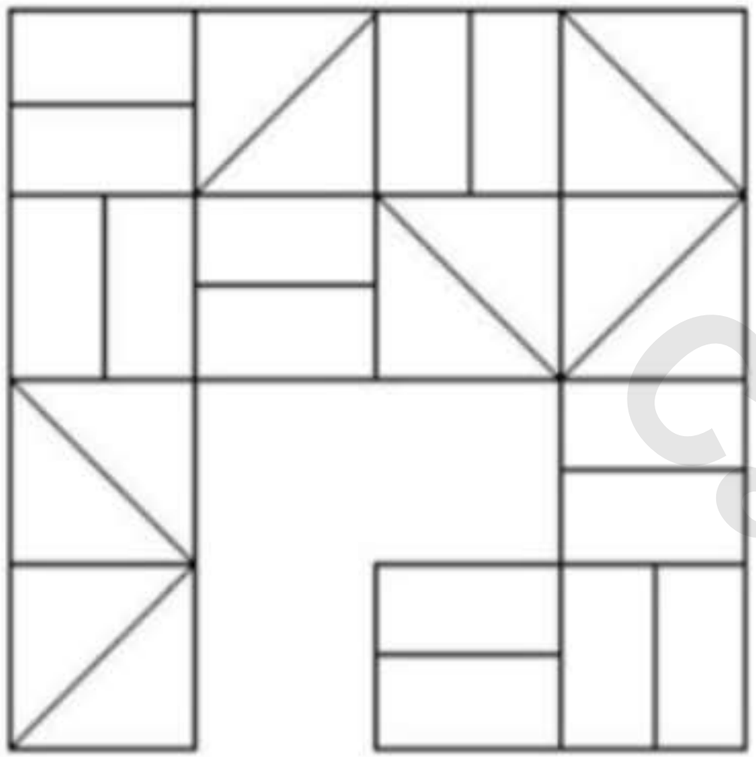

Q.29 Which of the answer figure best fits the missing space in the Question Figure

Options :

a.

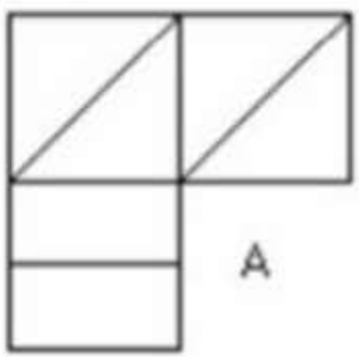

b.

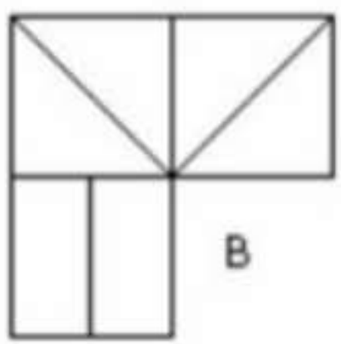

Careers360

c. 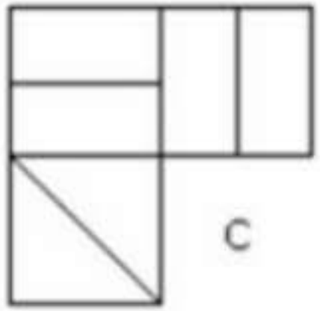

d. 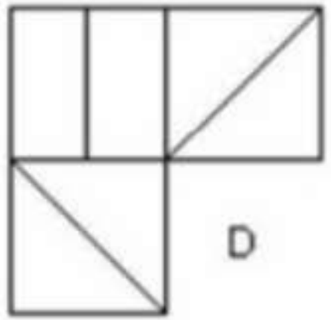

- Chosen Option : --
- Correct Answer: d

Q.30 Using DeMorgan's Law, which of the following is equivalent to the statement A' ∩ B

Options :

a. A U B

b. A' U B'

c. A U B'

d. (A U B')'

- Chosen Option : --
- Correct Answer: d

Careers360

Q.30 Using DeMorgan's Law, which of the following is equivalent to the statement A' ∩ B

Options :

a. A U B

b. A' U B'

c. A U B'

d. (A U B')'

- Chosen Option : --
- Correct Answer: d

Q.31 BIM stands for

Options :

a. Built Intervention Matrix

b. Building Infrastructure Modeling

c. Build Innovate Market

d. Building Information Modeling

- Chosen Option : --
- Correct Answer: d

Q.32 Which of the following is a tautology?

Options :

a. I went there at 8, two hours after 6.

b. I went there at 8.

c. I went there in the morning.

Careers360

d. I went there past 7

- Chosen Option : --
- Correct Answer: a

Q.33 The following material is a metamorphic rock

Options :

a. Slate

b. Sandstone

c. Granite

d. Limestone

- Chosen Option : --
- Correct Answer: a

Q.34 Which Venn Diagram represents (A ∩ B)' U C

Options :

a.

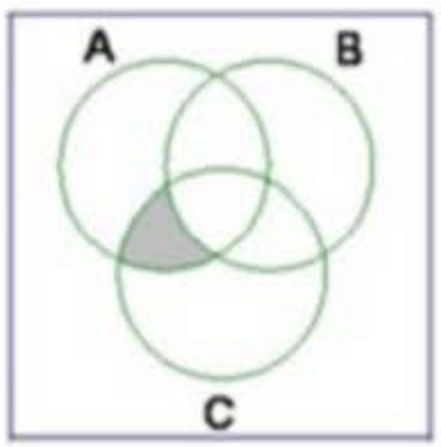

b.

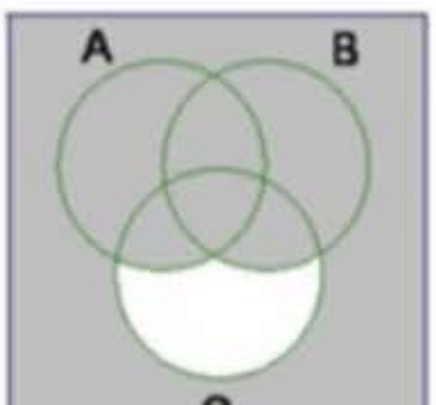

Careers360

c. 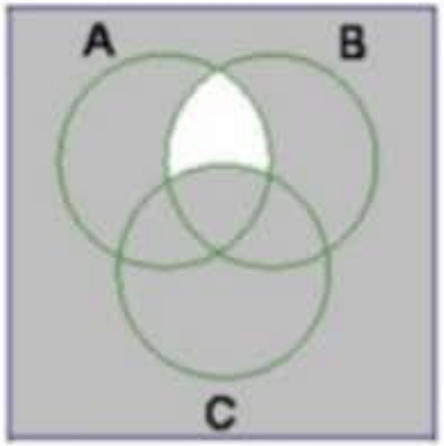

d. 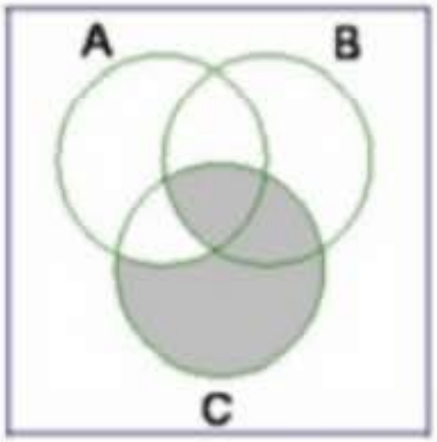

- Chosen Option : b
- Correct Answer: c

Q.35 If n is divisible by 30 then n is divisible by 2 and by 3 and by 5'; which of the follow statements is equivalent to this statement?

Options :

a. If n is divisible by 2 or divisible by 3 or divisible by 5 then n is divisible by 30.

b. If n is divisible by 2 and divisible by 3 and divisible by 5 then n is divisible by 30

c. If n is not divisible by 30 then n is not divisible by 2 or not divisible by 3 or not divisible b

d. If n is not divisible by 2 or not divisible by 3 or not divisible by 5 then n is not divisible by

- Chosen Option : --
- Correct Answer: d

Careers360

Q.36 What is the base shape of a tetrahedron

Options :

a. Square

b. Triangle

c. Rectangle

d. Hexagon

- Chosen Option : b
- Correct Answer: b

Q.37

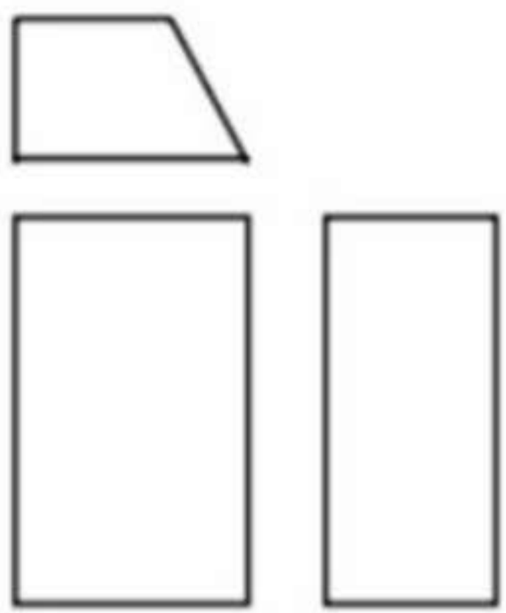

Which figure could be assembled using each of the provided pieces?

Options :

Careers360

Q.36 What is the base shape of a tetrahedron

Options :

a. Square

b. Triangle

c. Rectangle

d. Hexagon

- Chosen Option : b
- Correct Answer: b

Q.37

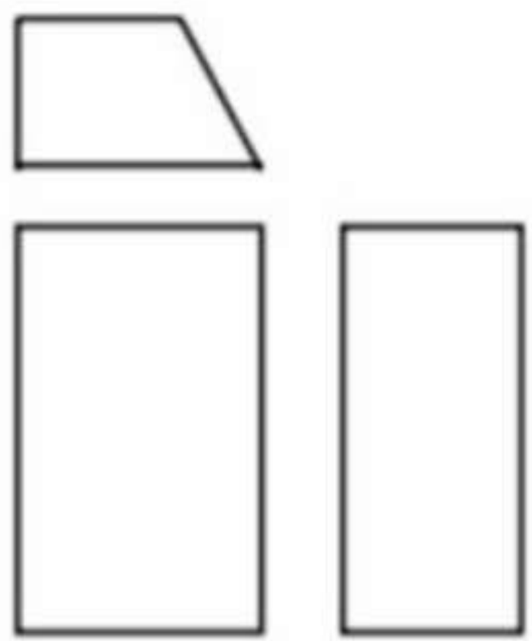

Which figure could be assembled using each of the provided pieces?

Options :

Careers360

- Chosen Option : --
- Correct Answer: a

Q.38 On the colour wheel the combination of Violet -Yellow or Orange - Blue are best described as

Options :

a. Complementary colours

b. Supplementary colours

c. Analogous colours

d. Monochromatic colours

- Chosen Option : --
- Correct Answer: a

Q.39

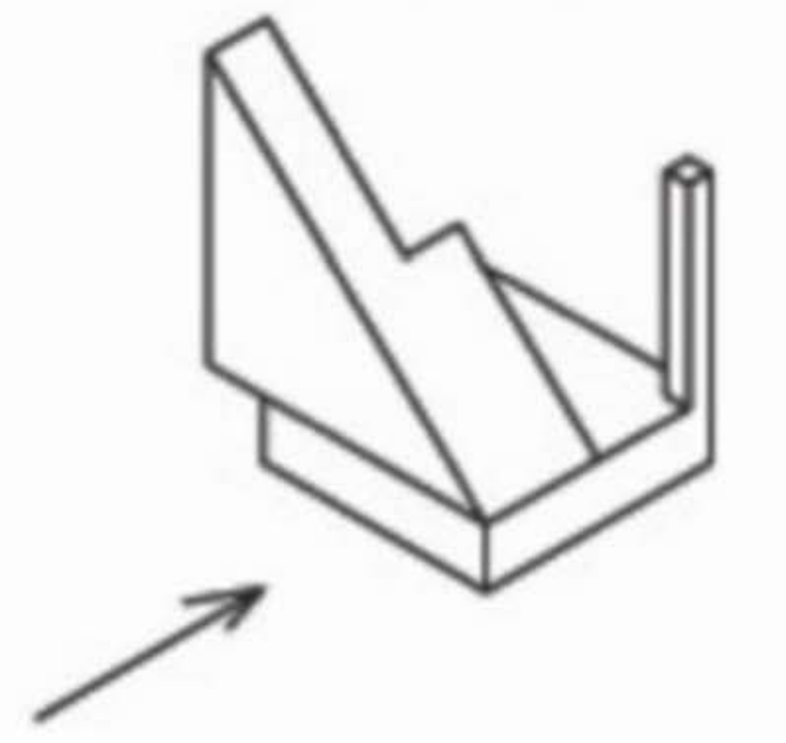

How does the object appear when seen from the direction of the arrow.

Options :

Careers360

a.

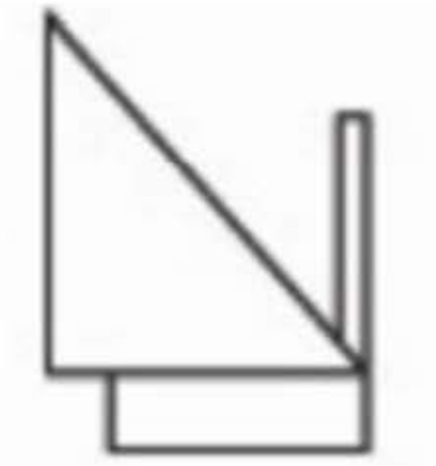

b.

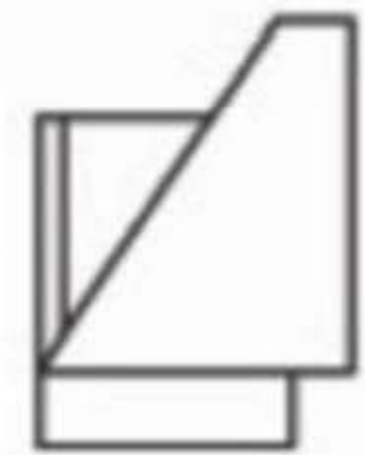

c.

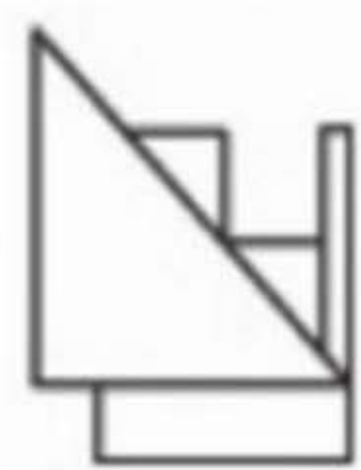

Careers360

c. 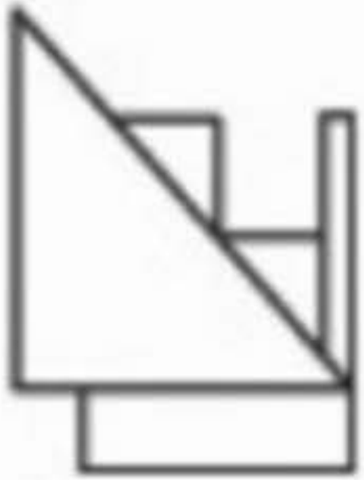

d. 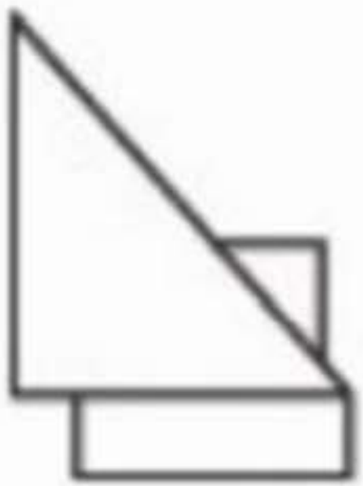

- Chosen Option : --
- Correct Answer: a

Q.40 Contour lines join place of equal

Options :

a. Rain fall

b. Atmospheric Pressure

c. Atmospheric Temperature

Careers360

Q.41 Which of the following statements is the negation of the statements "4 is odd or -9 is positive"?

Options :

a. 4 is even or -9 is not negative

b. 4 is odd or -9 is not negative

c. 4 is even and -9 is negative

d. 4 is odd and -9 is not negative

- Chosen Option : b
- Correct Answer: c

Q.42 What is tautology?

Options :

a. A meaningfully repetitive phrase

b. Saying the same thing twice in different words

c. Saying different things in the same words

d. A poetic repetitive phrase

- Chosen Option : c
- Correct Answer: b

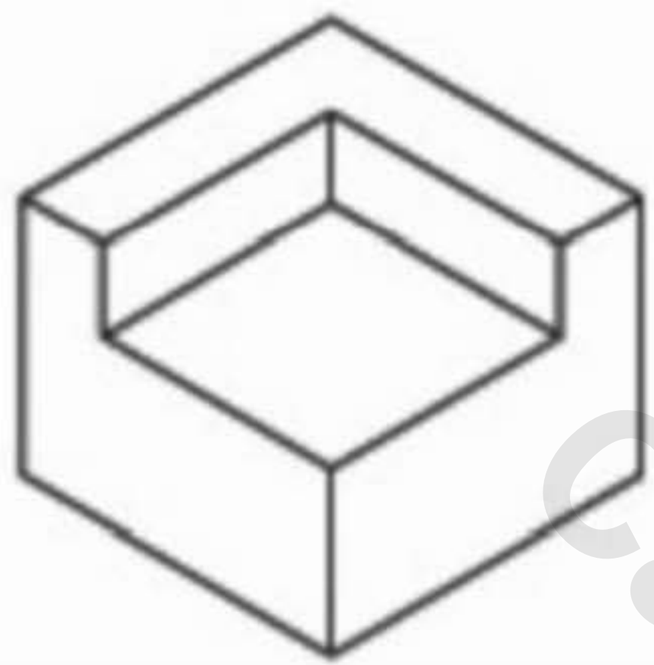

Q.43 How many surfaces does the object below contain?

Careers360

Options :

a. 8

b. 9

c. 10

d. 6

- Chosen Option : --
- Correct Answer: b

Q.44 A compound proposition that is neither a tautology nor a contradiction is called a

Options :

a. Contingency

b. Equivalence

c. Condition

d. Inference.

Careers360

- Chosen Option : c
- Correct Answer: a

Q.45

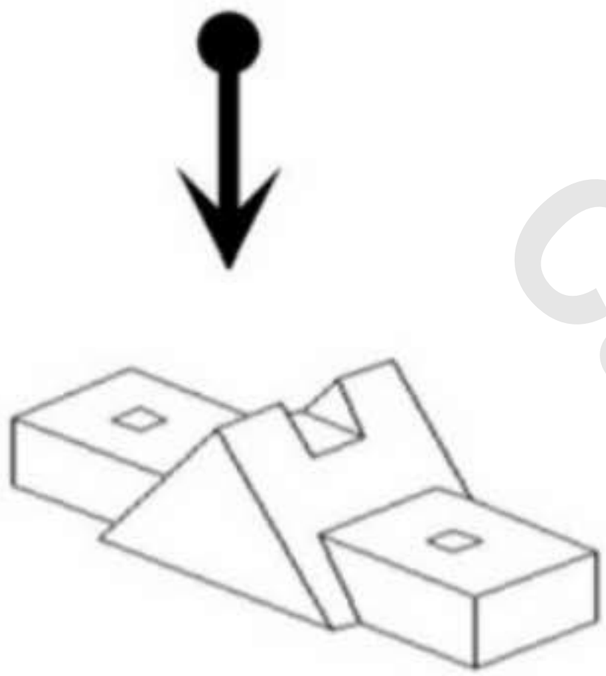

The figure shows a 3 dimensional view of an object. Identify the correct 2 dimensional top view from among the answers based on the direction of the arrow.

Careers360

Options :

a. 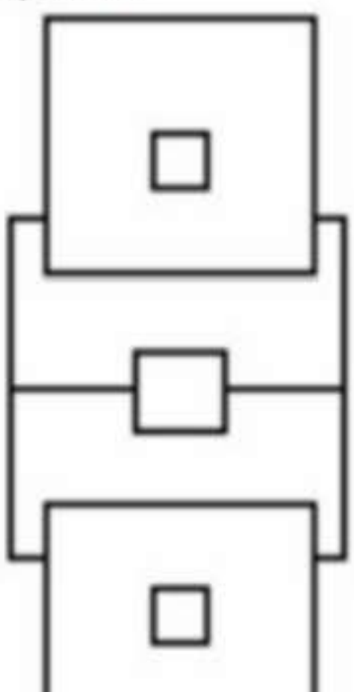

b.

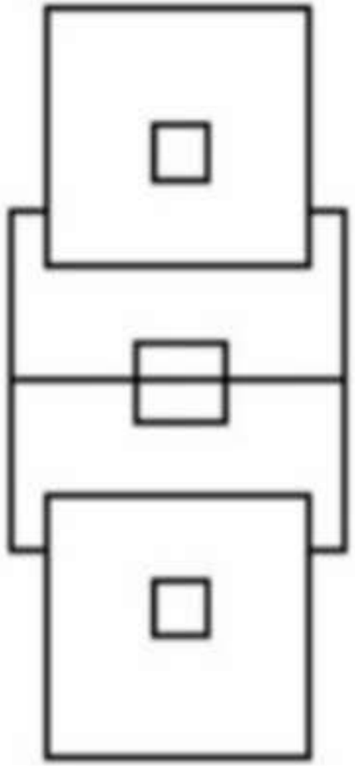

c.

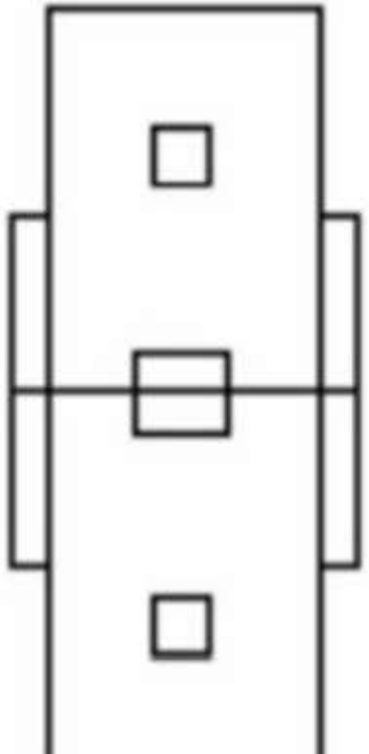

Careers360

d.

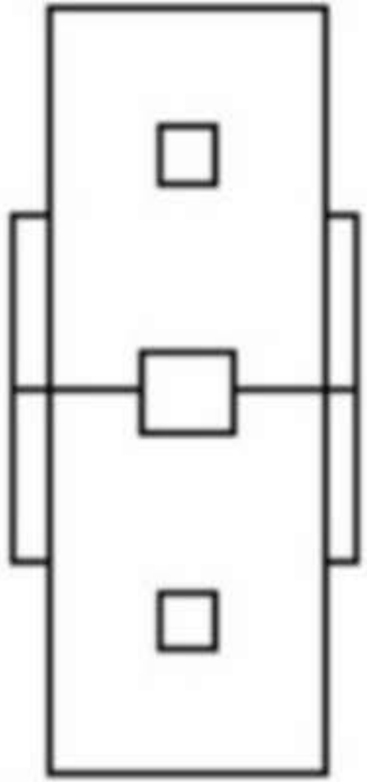

- Chosen Option : d
- Correct Answer: a

Q.46

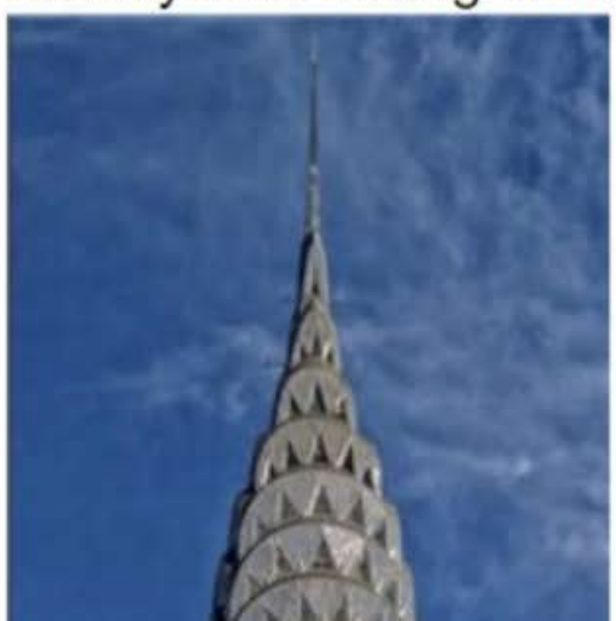

Identify the building in the picture below.

Careers360

Options :

a. Empire State Building

b. Chrysler Building

c. Burj Khalifa

d. Sears Tower

- Chosen Option : --
- Correct Answer: b

Q.47 What is the inverse of the conditional statement "A positive integer is a composite only if it has divisors other than 1 & itself"

Options :

a. If a positive integer has no divisors other than 1 and itself, then it's not composite.

b. If a positive integer is not composite, then it has no divisors other than 1 and itself.

c. A positive integer is a composite if it has divisors other than 1 and itself.

d. None of the above.

- Chosen Option : --
- Correct Answer: c

Q.48

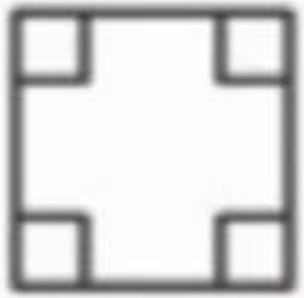

Identify the suitable object from the given options which relates to plan.

Careerago

Options :

a. 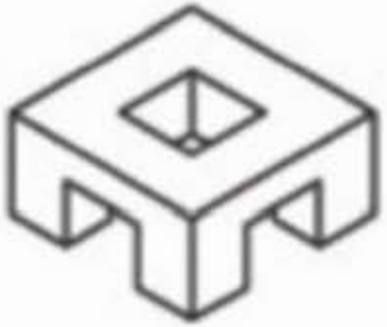

b. 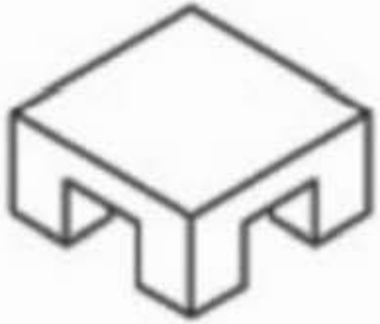

Careers360

d. 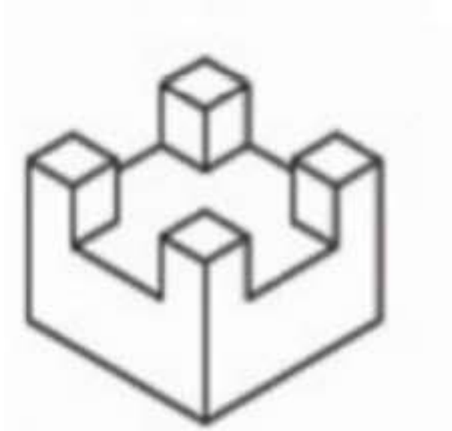

- Chosen Option : b
- Correct Answer: d

Q.49 Who designed Guggenheim Museum, Bilbao?

Options :

a. Frank Lloyd Wright

b. Frank Gehry.

c. Luis Barragan

d. Jorn Utzon

- Chosen Option : --
- Correct Answer: b

Q.50 How does the object appear when seen from the direction of the arrow

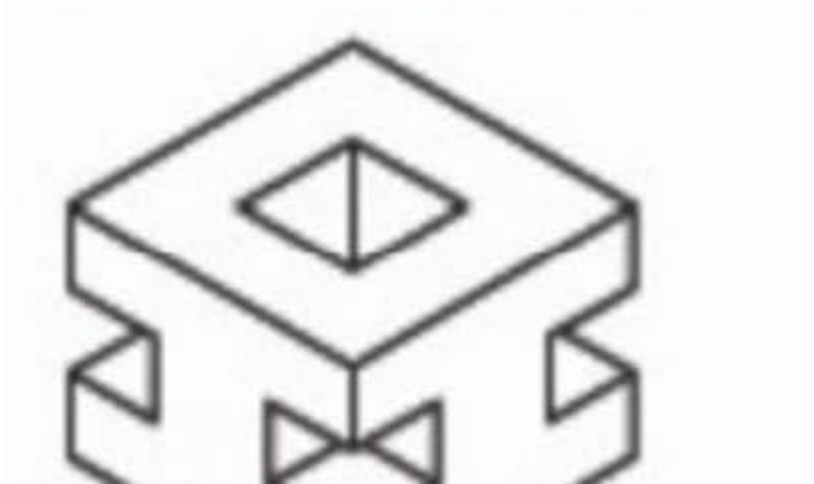

Careers360

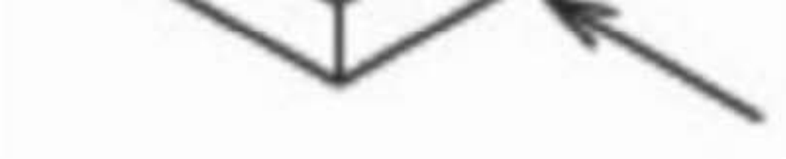

Options :

a. 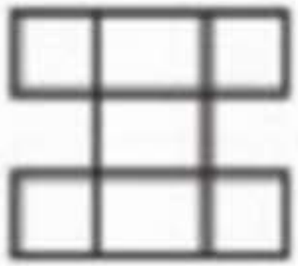

b. 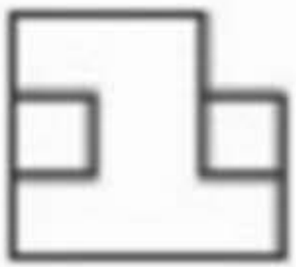

c. 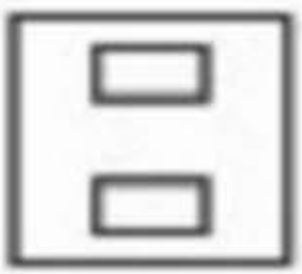

d. 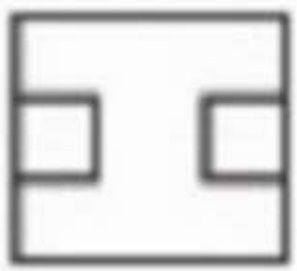

- Chosen Option : a
- Correct Answer: d

Careers360